Find a part

1 Draw counters to complete the part-whole models.

a)

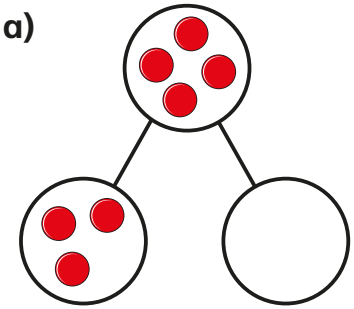

c)

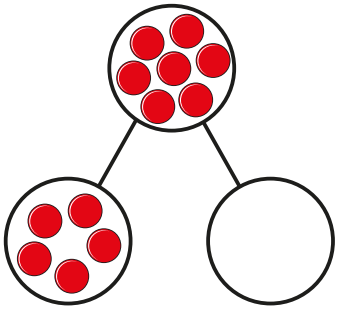

b)

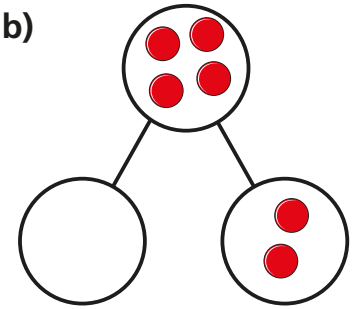

d)

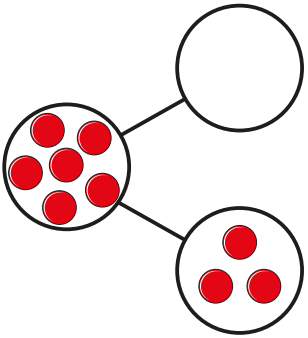

2 Complete the part-whole models and sentences.

a)

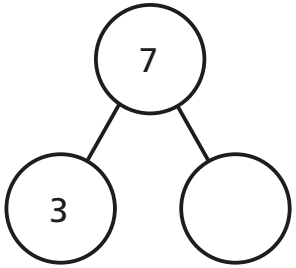

The whole is ☐

☐ is a part.

☐ is a part.

b)

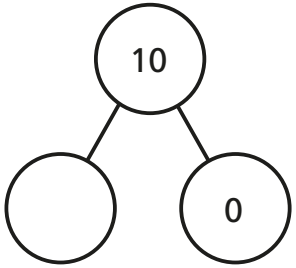

The whole is ☐

☐ is a part.

☐ is a part.

© White Rose Maths 2020

2 Complete the part-whole models and sentences.

a)

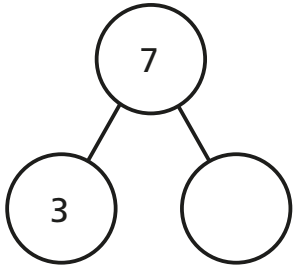

The whole is ☐

☐ is a part.

☐ is a part.

b)

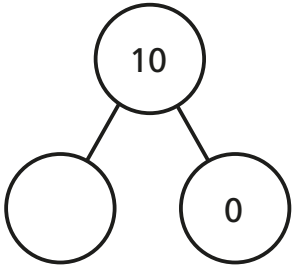

The whole is ☐

☐ is a part.

☐ is a part.

3

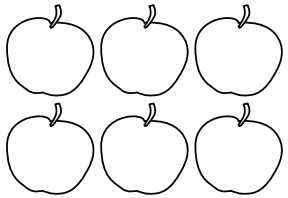

There are 6 apples in total.

- 2 apples are green.
- The rest are red.

Colour the apples and complete the sentence.

2 + ☐ = 6

4 There are 8 shapes in total.

- 3 of the shapes are squares.
- The rest are circles.

Draw a picture to show this.

How many circles are there?

5 Complete the number sentences.

4 + ☐ = 5

4 + ☐ = 4

☐ + 1 = 4

5 = ☐ + 4

© White Rose Maths 2019